03.03.2021

WAL to compare intervals of time (using clock faces – analogue).

Do it:

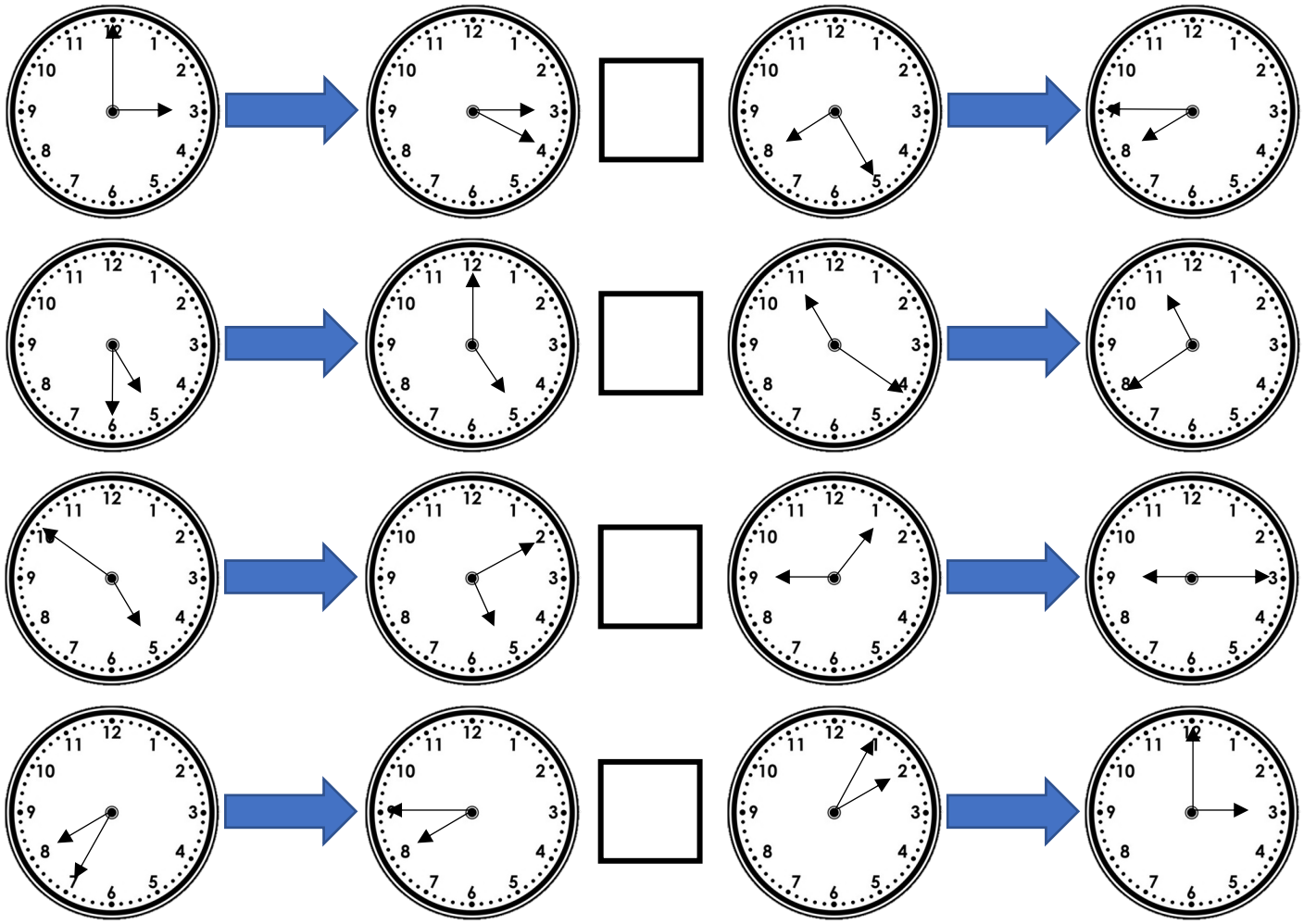

Use <, > or = to complete the statements.

Secure it:

True or false? Explain why.

1. 25 minutes is less than half an hour.
2. 50 minutes is more than an hour.
3. An hour and a quarter is more than 80 minutes.
4. Half past two to five minutes to 3 is longer than 20 minutes.

Deepen it:

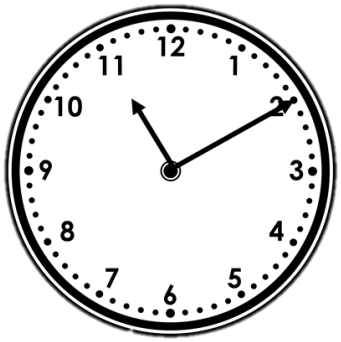

It takes Colin 5 minutes to complete three maths problems. How many problems can he complete in this duration of time?

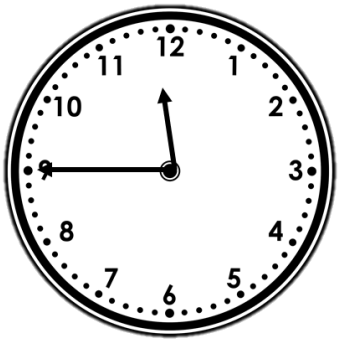

If he started at 25 to 4 and completed the same amount of questions, what time would he finish?